"Styles come and go. Good design is a language, not a style." –Massimo Vignelli

SMAIDET- 2020 [PAPER:1]

(AFFILIATED TO **CHARUTAR VIDYAMANDAL UNIVERSITY)**

APTITUED TEST

Time: 1 hour
Total Marks: 100

NOTES:

1. Please switch off your handset while in examination hall.
2. Write your name clearly on the right side upper corner of your page.
3. Only paper provided to you online and used that as question paper.
4. Draw only on one side of the paper.
5. Answer each question by drawing representation only.
6. Return your answer sheet through Email to principal.smaid@cvmu.edu.in or rumasmaid@gmail.com as converted in JPEG format.
7. Follow the following procedure to send your answer sheets…
   Step :1 Complete your answer sheets
   Step :2 Use your phone to take a photo of your Answer sheets
   Step: 3 Whatsapp this photo to 9904221479
   Step :4 **Our college will contact you soon with the result.**

Q1. Draw as many objects as possible with at least one square in it. They can be any objects below your eye level.

Q2.

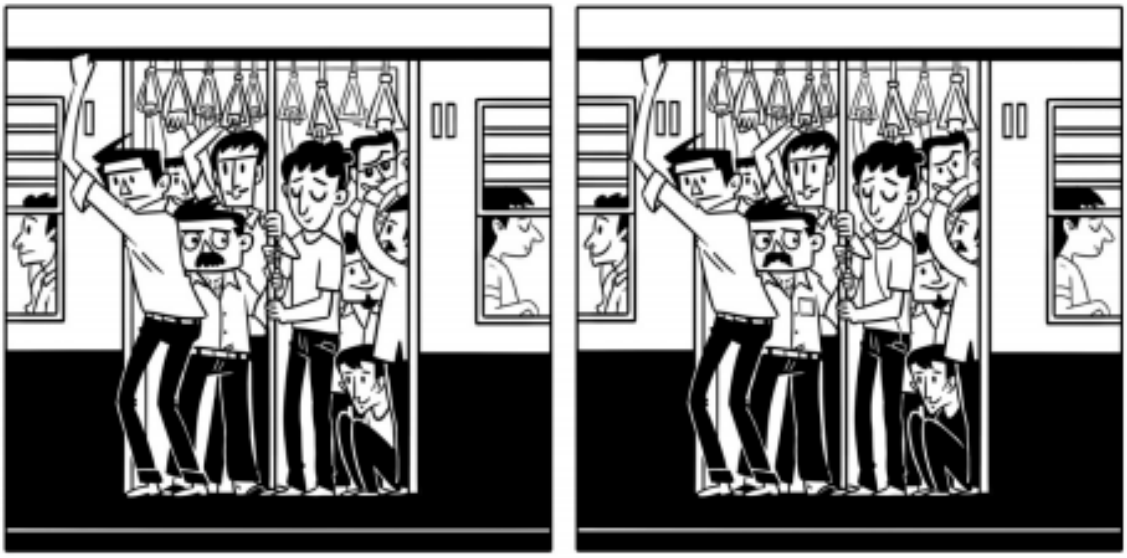

What is the number of differences between the two images?

Q3.

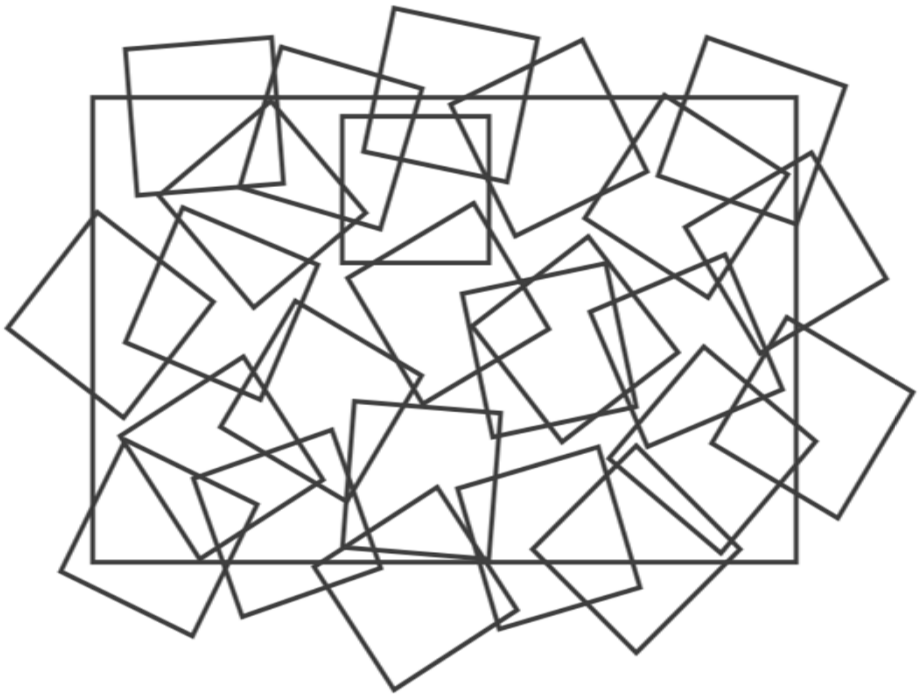

How many squares amperes in the image given below?

Q4. Draw the fruits as many as possible, which are oval in a shape and round in a shape?

"Styles come and go. Good design is a language, not a style." –Massimo Vignelli

SMAIDET- 2020 [PAPER:2]

(AFFILIATED TO **CHARUTAR VIDYAMANDAL UNIVERSITY)**

APTITUED TEST

Time: 1 hour
Total Marks: 100

NOTES:

1. Please switch off your handset while in examination hall.
2. Write your name clearly on the right side upper corner of your page.
3. Only paper provided to you online and used that as question paper.
4. Draw only on one side of the paper.
5. Answer each question by drawing representation only.
6. Return your answer sheet through Email to principal.smaid@cvmu.edu.in or rumasmaid@gmail.com as converted in JPEG format.
7. Follow the following procedure to send your answer sheets…
   Step :1 Complete your answer sheets
   Step :2 Use your phone to take a photo of your Answer sheets
   Step: 3 Whatsapp this photo to 9904221479
   Step :4 **Our college will contact you soon with the result**

Q1. Name and draw the instruments in compass box.

Q2. Intersect 3 squares in different compositions. Try to explore combinations as many as possible.

Q3.

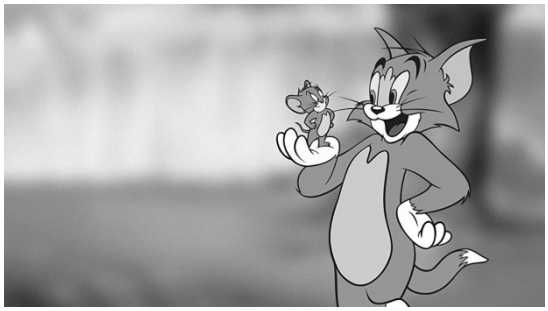

The character belongs to which cartoon animation?

Q4. Draw a 4-5 different shapes of door handles

"Good design is obvious. Great design is transparent." –Joe Sparano

"Styles come and go. Good design is a language, not a style." –Massimo Vignelli

SMAIDET- 2020 [PAPER:3]

(AFFILIATED TO **CHARUTAR VIDYAMANDAL UNIVERSITY)**

APTITUED TEST

Time: 1 hour
Total Marks: 100

NOTES:

1. Please switch off your handset while in examination hall.
2. Write your name clearly on the right side upper corner of your page.
3. Only paper provided to you online and used that as question paper.
4. Draw only on one side of the paper.
5. Answer each question by drawing representation only.
6. Return your answer sheet through Email to principal.smaid@cvmu.edu.in or rumasmaid@gmail.com as converted in JPEG format.
7. Follow the following procedure to send your answer sheets…
   - Step :1 Complete your answer sheets
   - Step :2 Use your phone to take a photo of your Answer sheets
   - Step: 3 Whatsapp this photo to 9904221479
   - Step :4 **Our college will contact you soon with the result**

Q1.

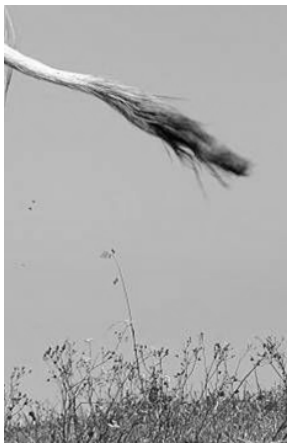

Identify the animal from the tail shown in the image below.

A. COW

B. HORSE

C. BUFFALO

D. ELEPHANT

Q2. Give the list of Indian currency notes and coins in use.

Q3.

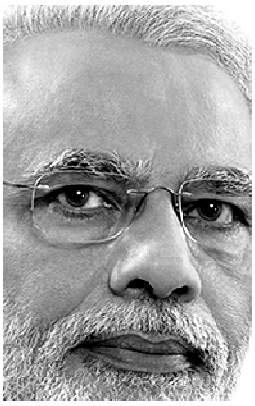

Identify the person from the photograph shown below.

Q4. Make a one boat and one plane from any paper.

Q5.

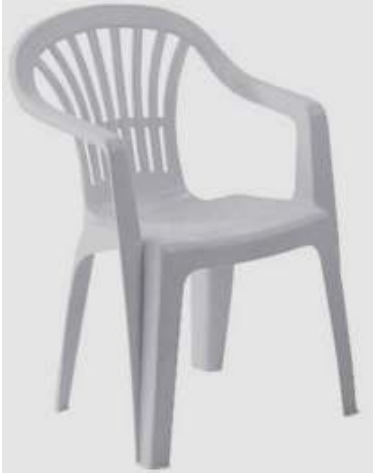

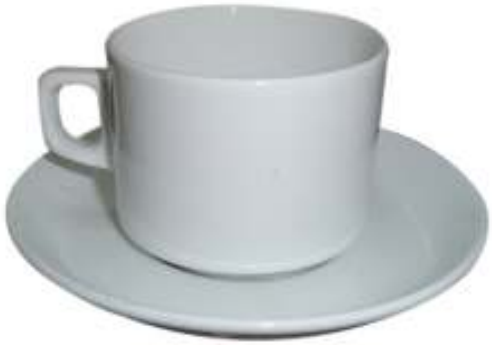

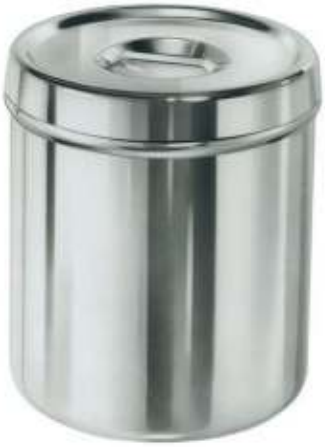

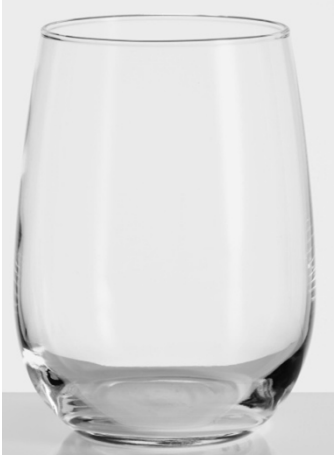

Mention the materials for the products shown below.

"Good design is obvious. Great design is transparent." –Joe Sparano

"Styles come and go. Good design is a language, not a style." –Massimo Vignelli

SMAIDET- 2020 [PAPER:4]

(AFFILIATED TO **CHARUTAR VIDYAMANDAL UNIVERSITY)**

APTITUED TEST

Time: 1 hour
Total Marks: 100

NOTES:

1. Please switch off your handset while in examination hall.
2. Write your name clearly on the right side upper corner of your page.
3. Only paper provided to you online and used that as question paper.
4. Draw only on one side of the paper.
5. Answer each question by drawing representation only.
6. Return your answer sheet through Email to principal.smaid@cvmu.edu.in or rumasmaid@gmail.com as converted in JPEG format.
7. Follow the following procedure to send your answer sheets…
   Step :1 Complete your answer sheets
   Step :2 Use your phone to take a photo of your Answer sheets
   Step: 3 Whatsapp this photo to 9904221479
   Step :4 **Our college will contact you soon with the result**

Q1.

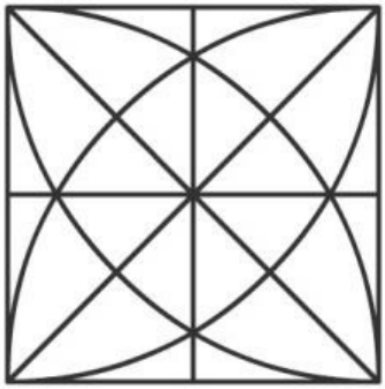

An intersection is a point where two or more lines/curves meet or cross. How many intersections are there in the figure given below?

Q2. Draw line drawings of 5 elements lying in front of your eyes.

Q3.

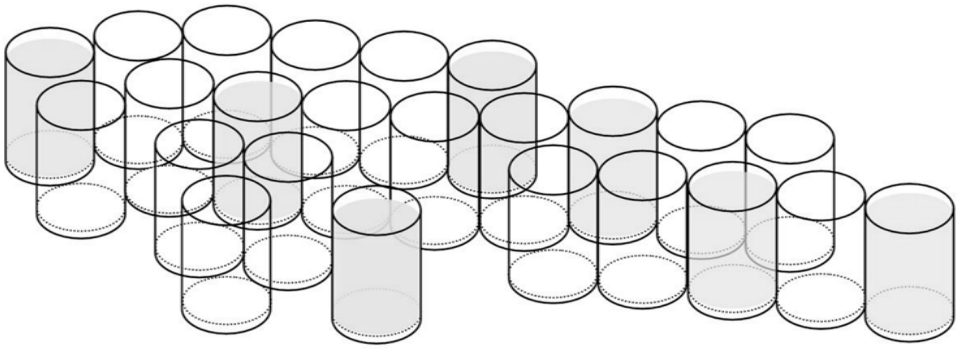

How many glasses will remain empty if you half-fill some of the empty glasses, from the given set of filled glasses?

Q4. Draw 5 different types of tea cups.

Q5. Draw 5 different types of tea cups.

"Styles come and go. Good design is a language, not a style." –Massimo Vignelli

SMAIDET- 2020 [PAPER:5]

(AFFILIATED TO **CHARUTAR VIDYAMANDAL UNIVERSITY)**

APTITUED TEST

Time: 1 hour
Total Marks: 100

NOTES:

1. Please switch off your handset while in examination hall.
2. Write your name clearly on the right side upper corner of your page.
3. Only paper provided to you online and used that as question paper.
4. Draw only on one side of the paper.
5. Answer each question by drawing representation only.
6. Return your answer sheet through Email to principal.smaid@cvmu.edu.in or rumasmaid@gmail.com as converted in JPEG format.
7. Follow the following procedure to send your answer sheets…
   - Step :1 Complete your answer sheets
   - Step :2 Use your phone to take a photo of your Answer sheets
   - Step: 3 Whatsapp this photo to 9904221479
   - Step :4 **Our college will contact you soon with the result**

Q1. Draw a step-by-step procedure to make a cup of tea, in maximum SEVEN steps.

Q2. Make a sketch of a plate with pieces of onions and tomatoes.

Q3.

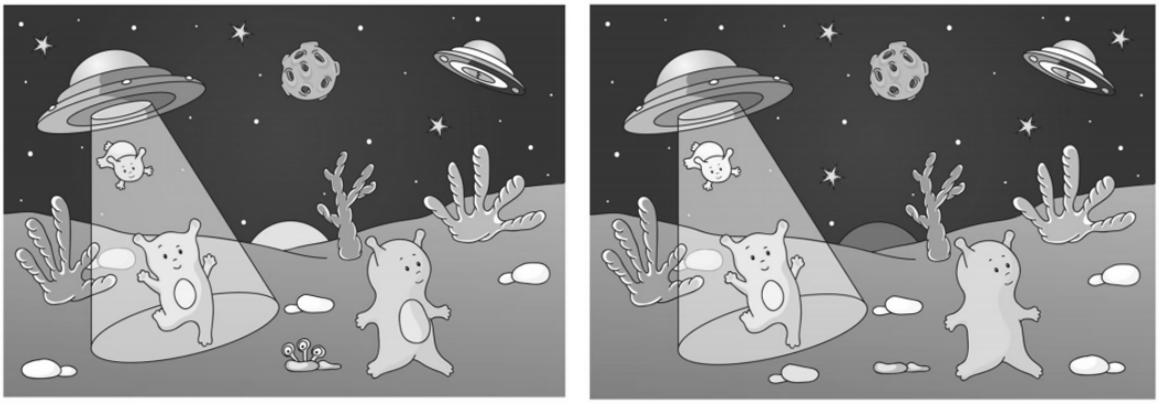

Spot the 08 difference

"Good design is obvious. Great design is transparent." –Joe Sparano

"Styles come and go. Good design is a language, not a style." –Massimo Vignelli

SMAIDET- 2020 [PAPER:1]

(**CHARUTAR VIDYAMANDAL UNIVERSITY INSTITUTE)**

APTITUED TEST (ONLINE)

Time: 1 hour
Total Marks: 100

NOTES:

1. Write your name clearly on the right side upper corner of your page.
2. Answer each question by drawing representation only.
3. Return your answer sheet through Email to principal.smaid@cvmu.edu.in or rumasmaid@gmail.com as converted in JPEG format.
4. Follow the following procedure to send your answer sheets…
   Step :1 Complete your answer sheets
   Step :2 Use your phone to take a photo of your Answer sheets
   Step: 3 Whatsapp this photo to 9904221479
   Step :4 **Our college will contact you soon with the result.**

Q1. Draw as many objects as possible with at least one square in it. They can be any objects below your eye level.

Q2.

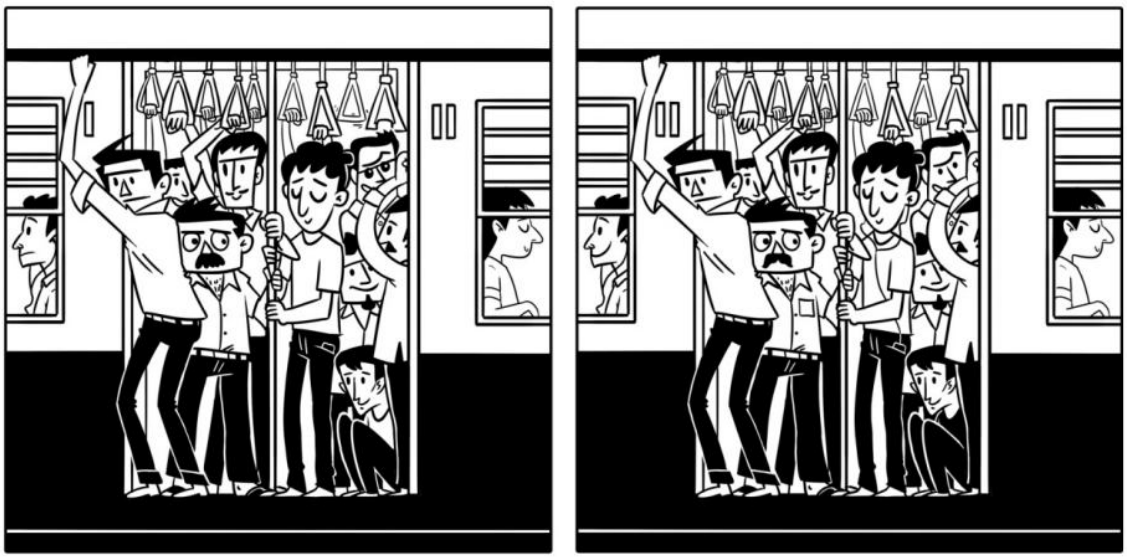

What is the number of differences between the two images?

Q3.

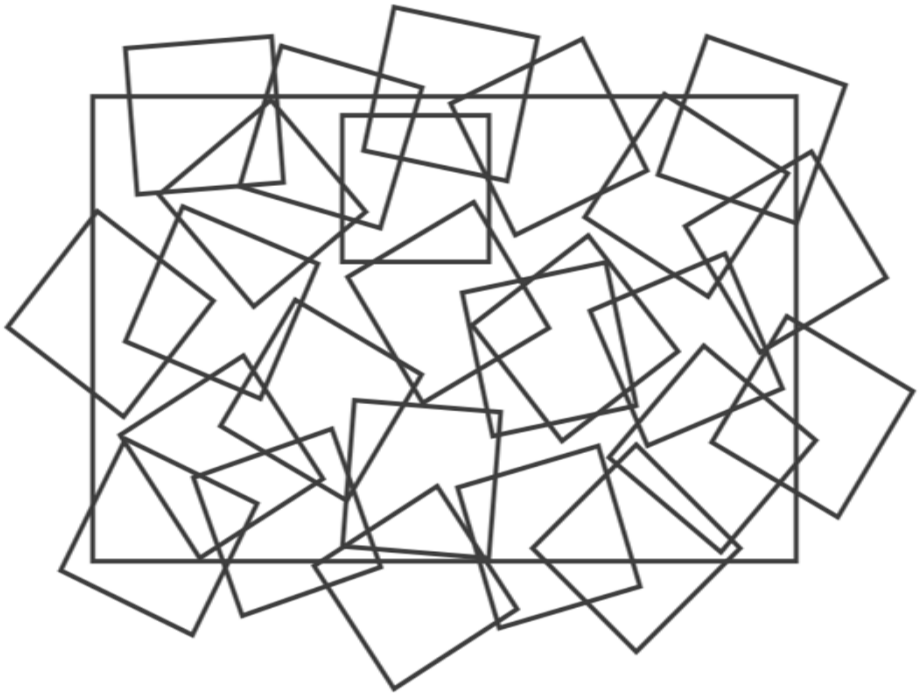

How many squares amperes in the image given below?

Q4. Draw the fruits as many as possible, which are oval in a shape and round in a shape?